Name Date



# How Many Counters?

Stop working when Jill and Ted have collected 15 together.

| | Draw counters. | How many in all? |
|---|---|---|
| 1 Jill rolled 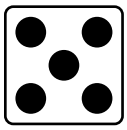 . | 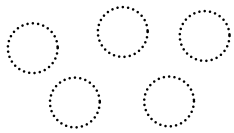 | 5 |
| 2 Ted rolled 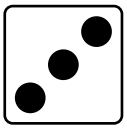 . | | ____ |
| 3 Jill rolled 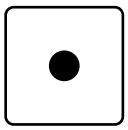 . | | ____ |
| 4 Ted rolled 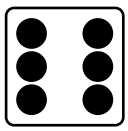 . | | ____ |
| 5 Jill rolled 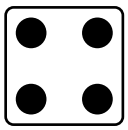 . | | ____ |

© Pearson Education, Inc.