Name Date

Which Number Is Larger?

Circle the clown who is balancing more balls.

1

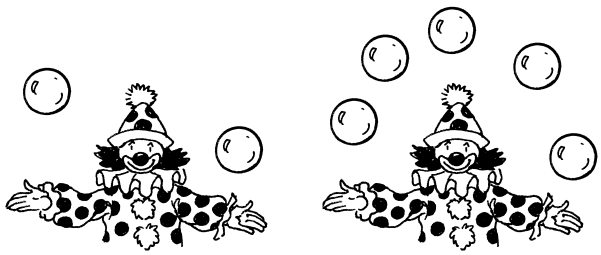

2

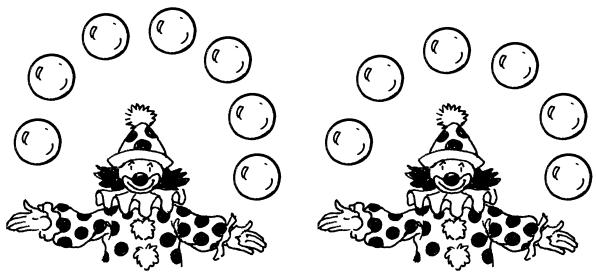

3

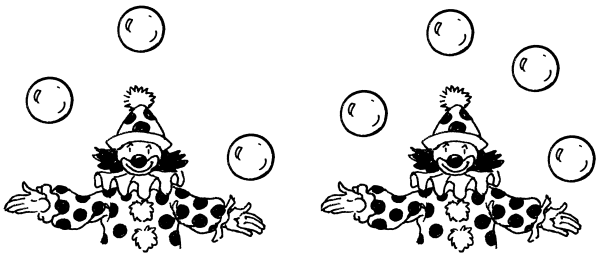

4

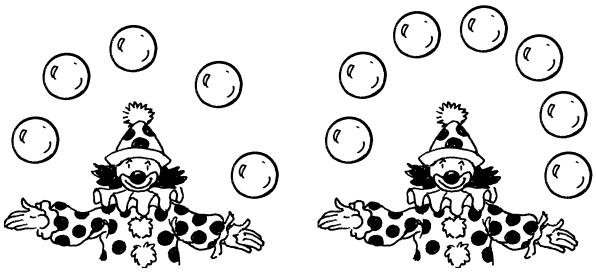

5

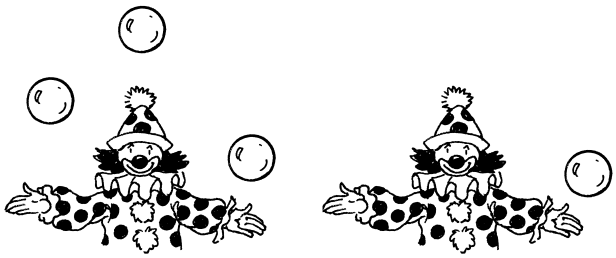

6

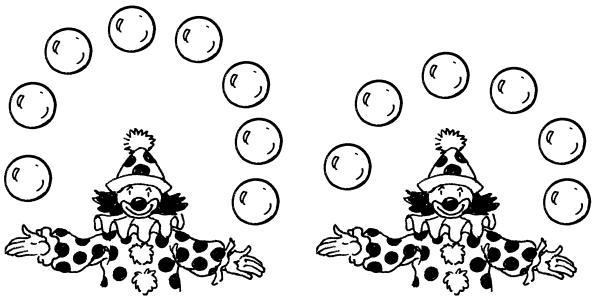

© Pearson Education, Inc.