Name Date

Building Number Sense

What's the Sum?

Find the sum of the two numbers.

	What's the sum?
1 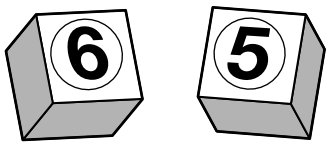	_____
2 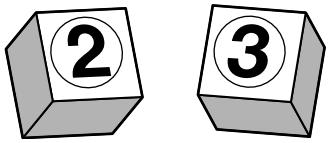	_____
3 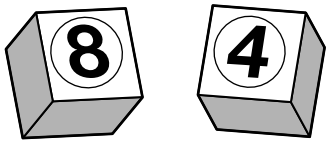	_____
4 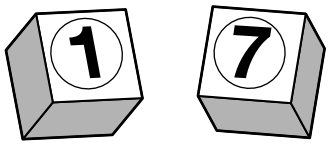	_____

Mixed Review and Test Prep

5 Which pattern-block "snake" is made with 8 blocks?

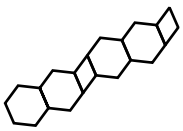

Ⓐ

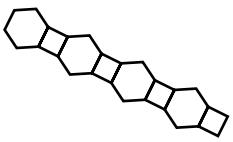

Ⓑ

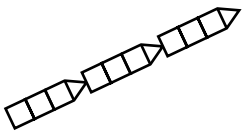

Ⓒ

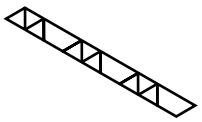

Ⓓ

© Pearson Education, Inc.