Name Date

Building Number Sense

How Many?

Count each group of objects. Write how many.

1

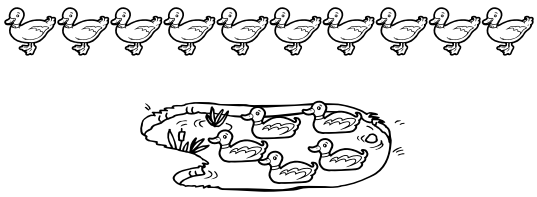

How many? _____

2

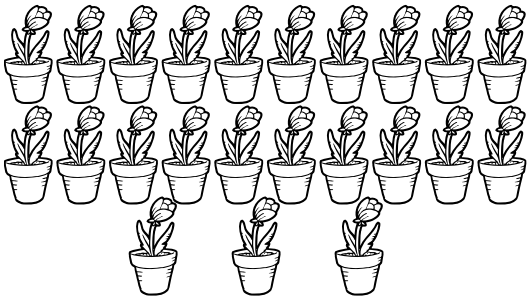

How many? _____

3

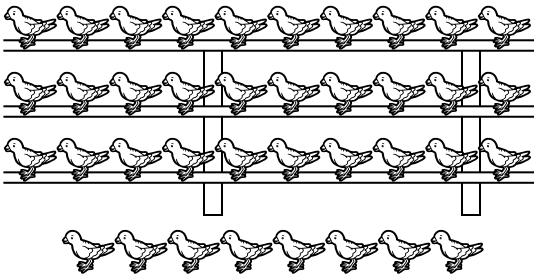

How many? _____

4

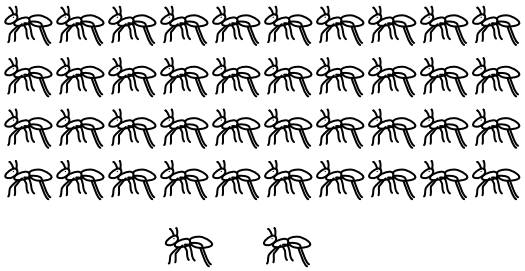

How many? _____

5

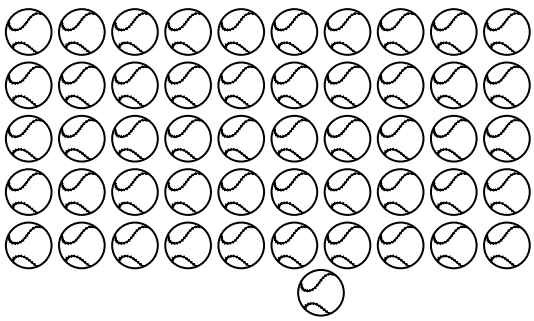

How many? _____

6

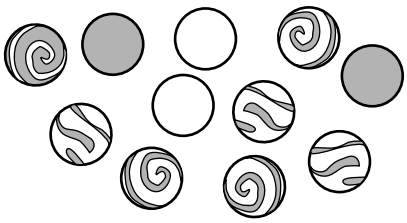

How many? _____

© Pearson Education, Inc.