Name Date

How Many in All?

Write how many of each shape.
Then write how many blocks
in all.

1 Shape 1

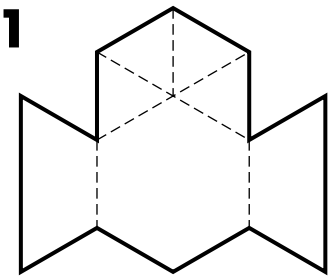

Shape						
How many?	____	____	____	____	____	____

Total blocks ____

2 Shape 2

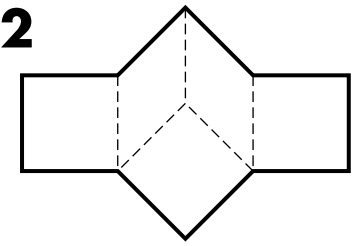

Shape						
How many?	____	____	____	____	____	____

Total blocks ____

© Pearson Education, Inc.