Name Date

And the Total Is ...

1

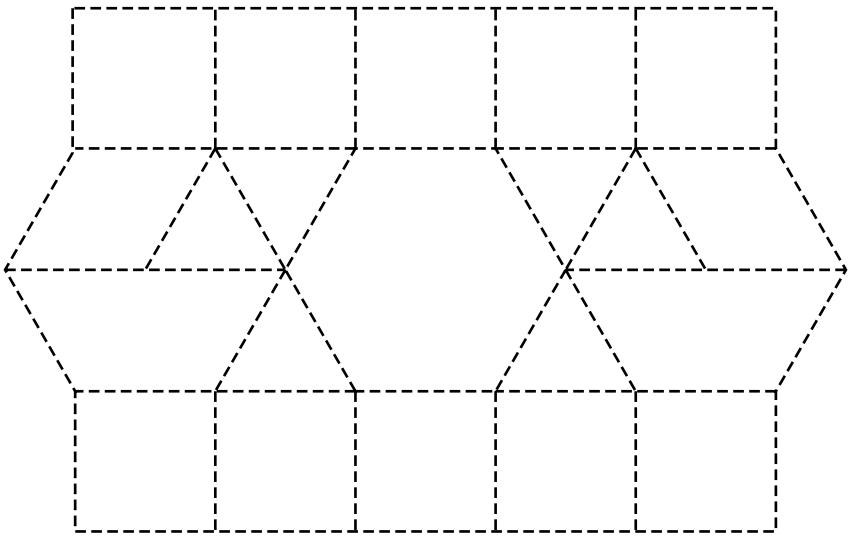

Color pattern blocks to make a design. Then fill in the chart to tell how many of each kind of block you used in your design.

Shape	⬡	⏢	▱	□	△	Total
How many?						

Mixed Review and Test Prep

2

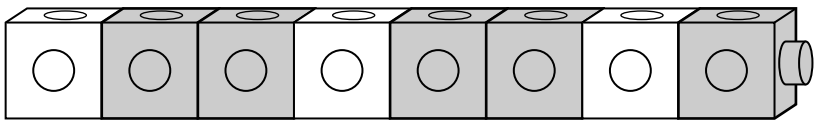

This train should have 12 cubes. How many more cubes are needed?

8 Ⓐ 5 Ⓑ 4 Ⓒ 3 Ⓓ

© Pearson Education, Inc.