Name Date

Same or Different?

Look at the first shape in the row. Then draw a line under the shapes that are the same size and shape.

1 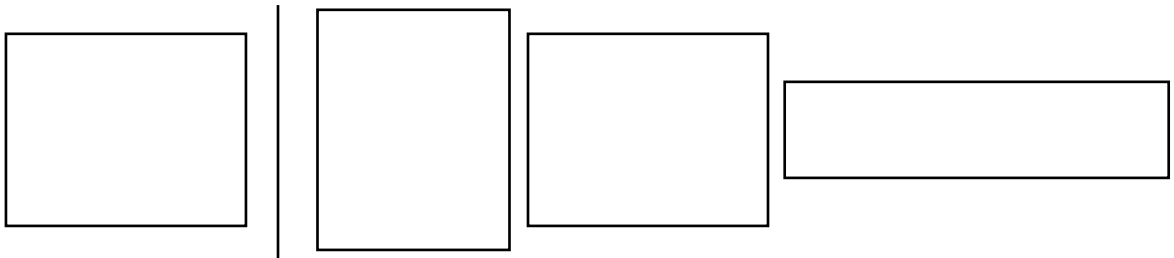

2 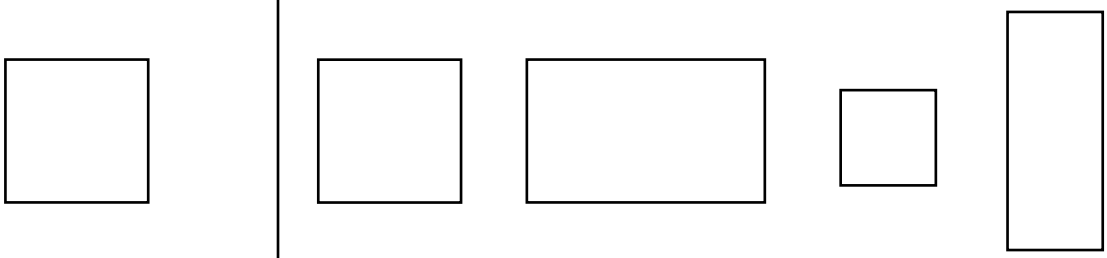

3 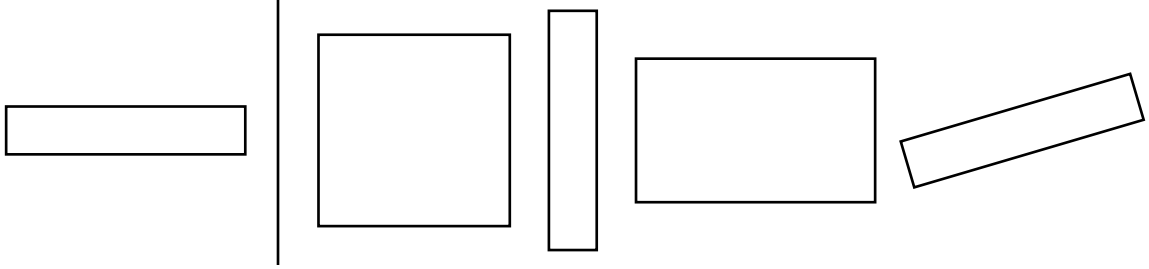

Mixed Review and Test Prep

4 Which number is the largest?

10	9	8	7
Ⓐ	Ⓑ	Ⓒ	Ⓓ

© Pearson Education, Inc.