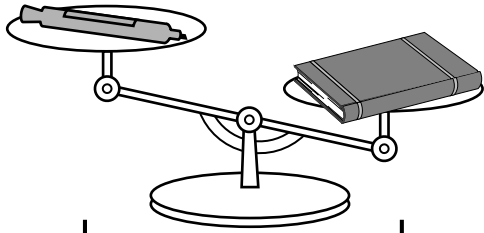


Bigger, Taller, Heavier, Smaller

This Is Heavier

Write the name of the object that is heavier.

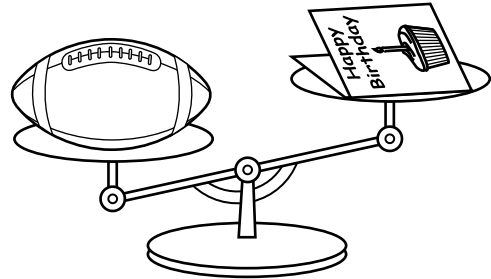
1



marker

book


2



football

card

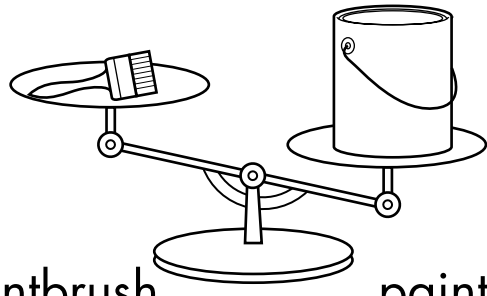
3



bear

block


4



paintbrush

paint

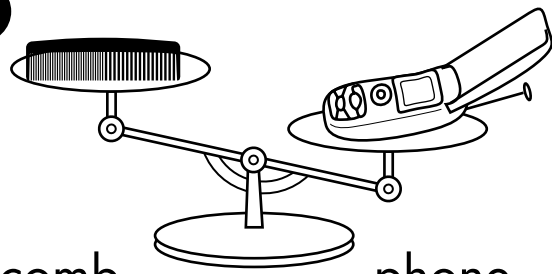
5



lunchbox

pennies

6



comb

phone
