Name Date

Fill the Shape

Write how many of each shape fills each outline.

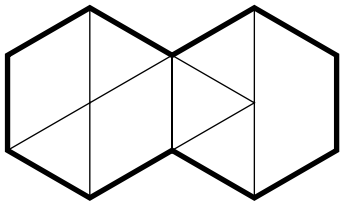

Puzzle 1

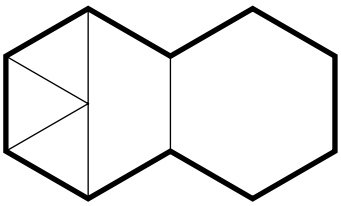

Puzzle 2

	Shape	How many?
1	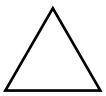	
2	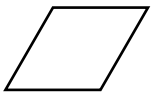	
3	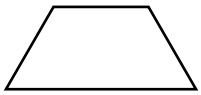	
4	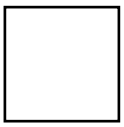	
5	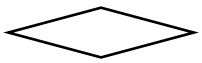	
6	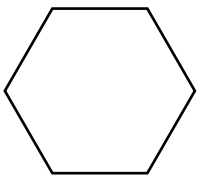	

	Shape	How many?
7	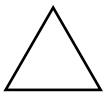	
8	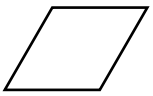	
9	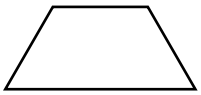	
10	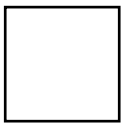	
11	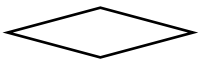	
12	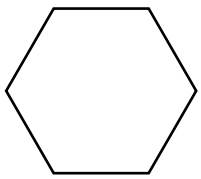	

© Pearson Education, Inc.